Name: _____ Primary 5-a-day Bronze

26th February

$48 \div 2$

4×6

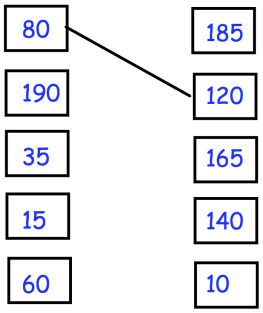

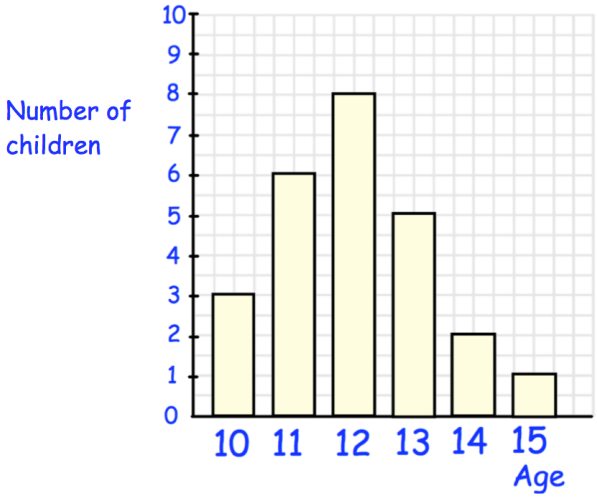

Draw lines to join **all the pairs** of number cards that have a **total of 200**

How many children are 13 years old?

How many students are there **in total**?

© Corbettmaths 2017